All About Numbers 0 to 10

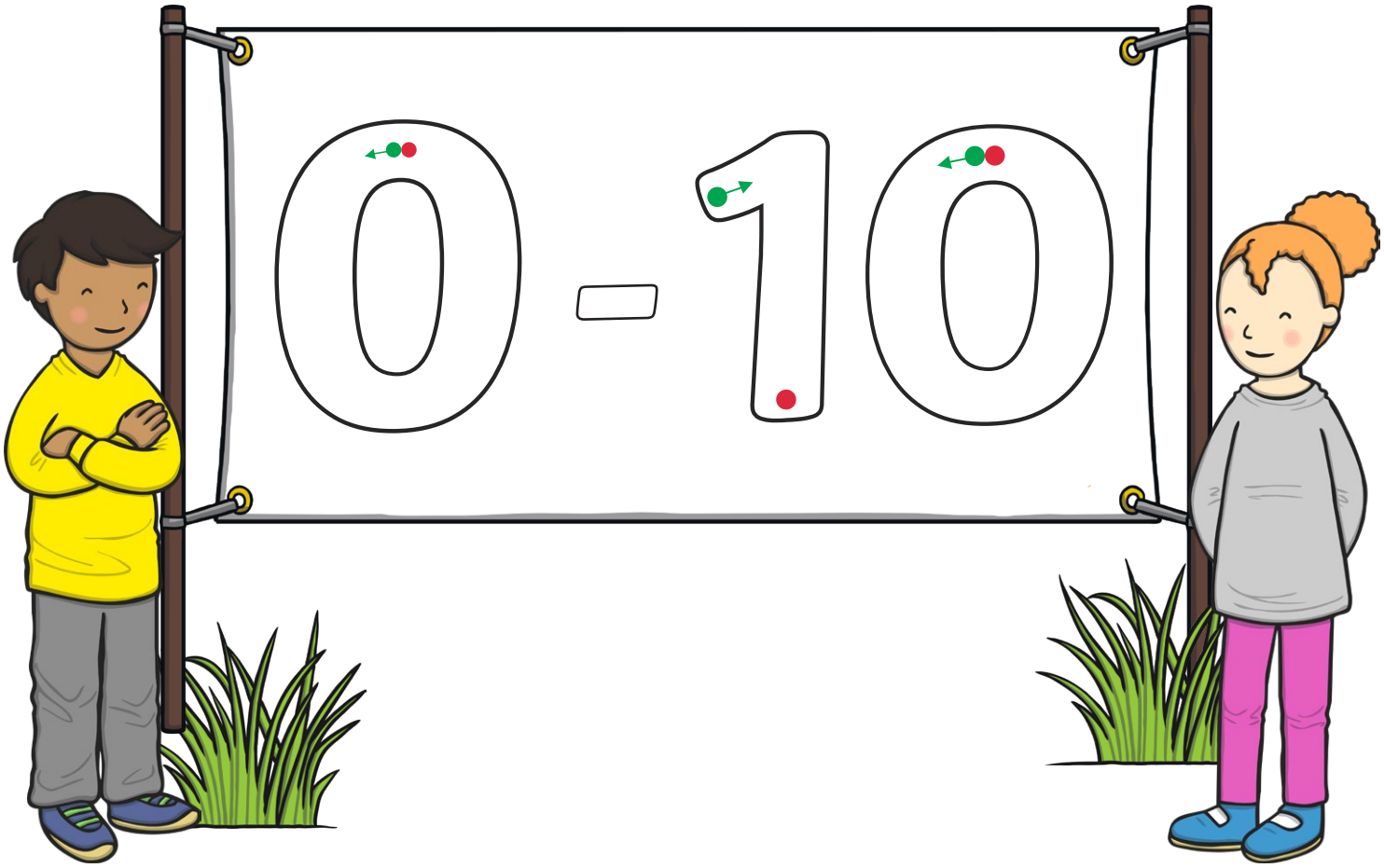

Number Formation Activity Booklet

visit twinkl.com

All About Number 0
Number Formation Activity

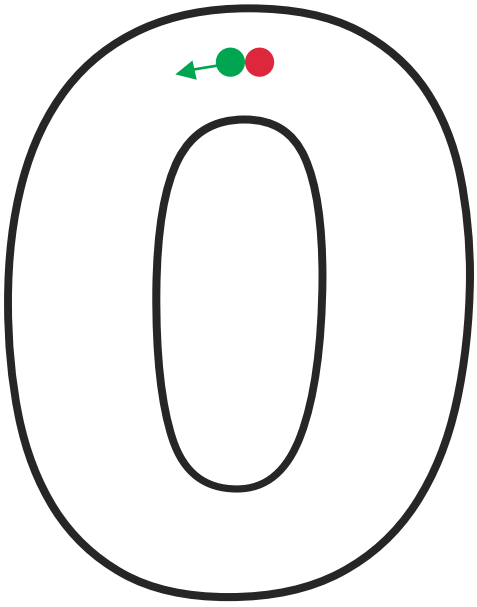

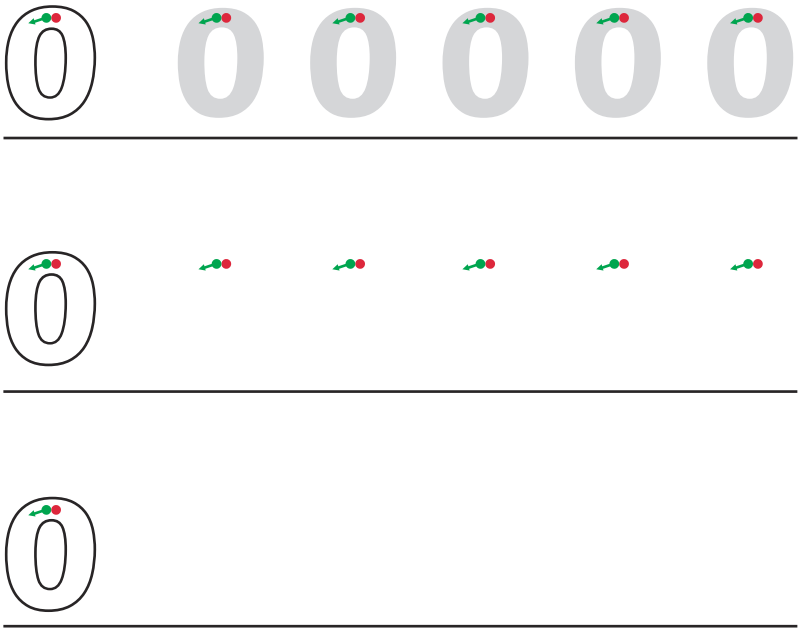

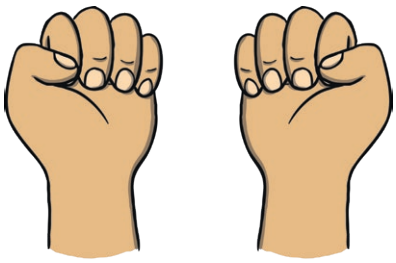

How many fingers are being shown?

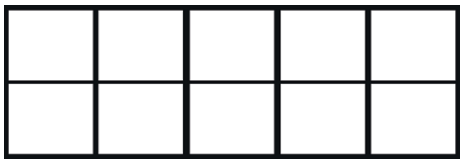

How many counters are in the ten-frame?

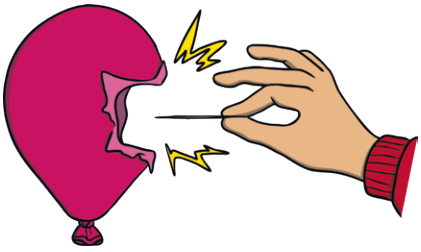

Oh no! Teddy had 1 balloon but it popped. How many balloons does he have left?

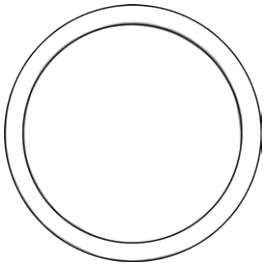

Teddy's friends were very hungry! How many cakes are left on the plate?

All About Number 1
Number Formation Activity

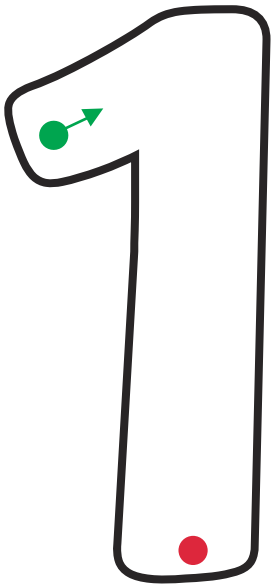

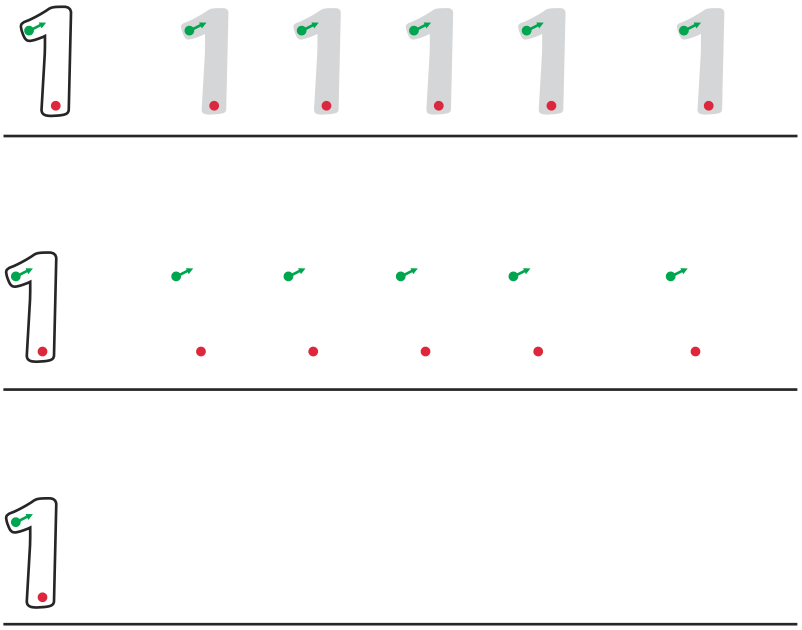

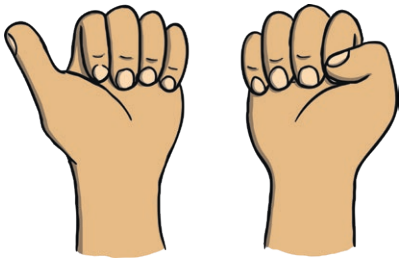

How many fingers are being shown?

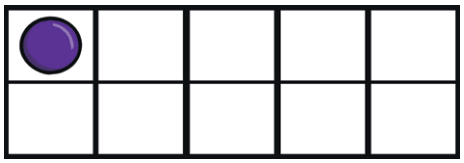

How many counters are in the ten-frame?

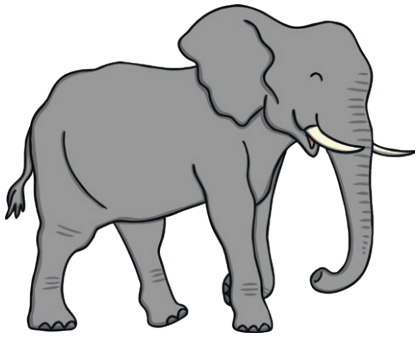

How many elephants can you see?

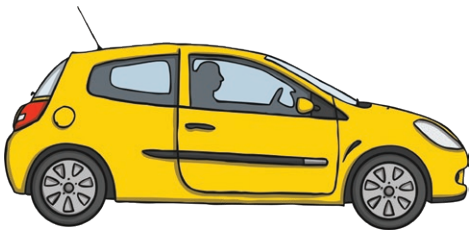

How many cars can you see?

All About Number 2
Number Formation Activity

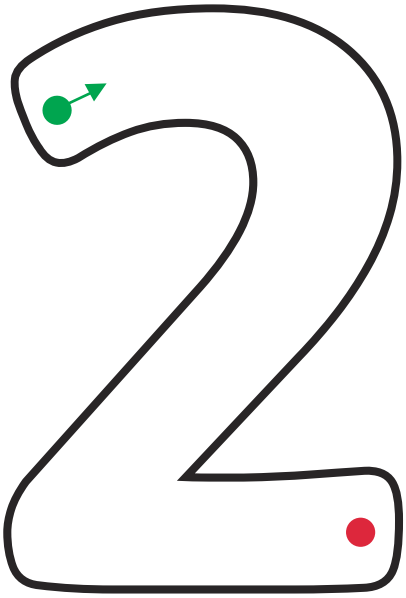

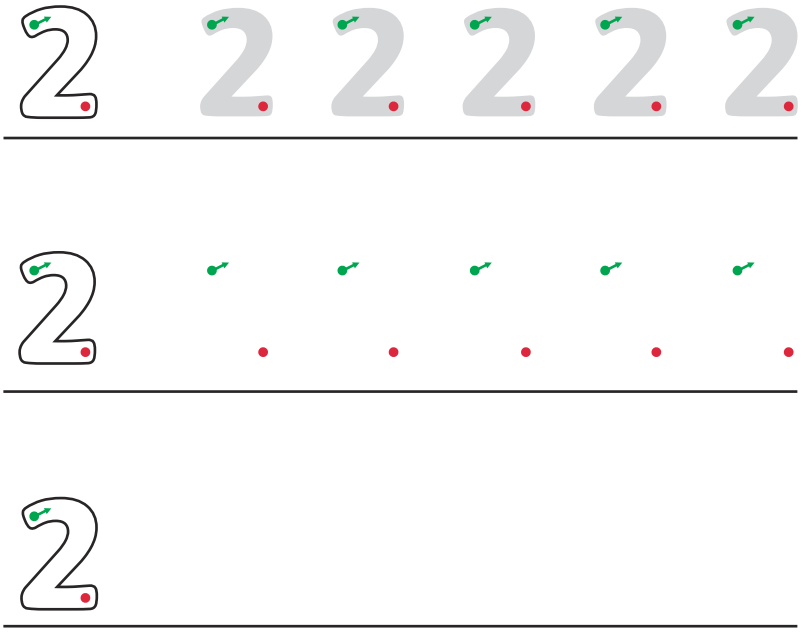

How many fingers are being shown?

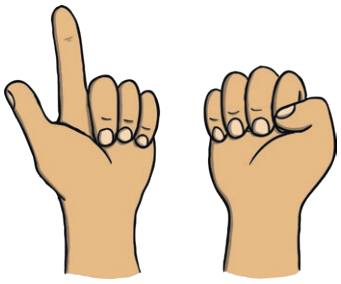

How many counters are in the ten-frame?

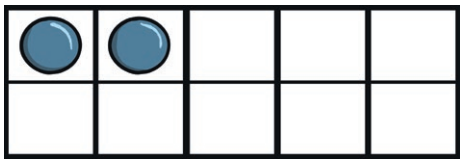

How many cats can you see?

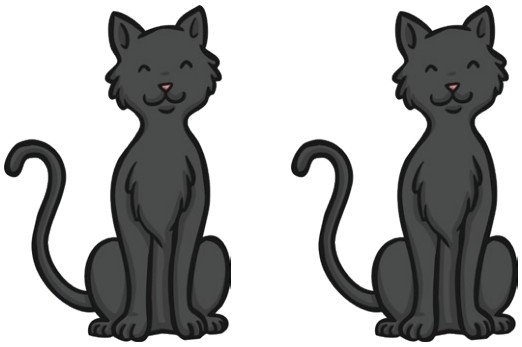

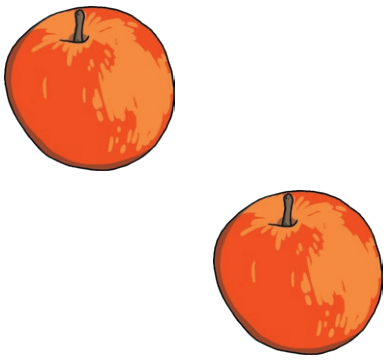

How many apples can you see?

All About Number 3
Number Formation Activity

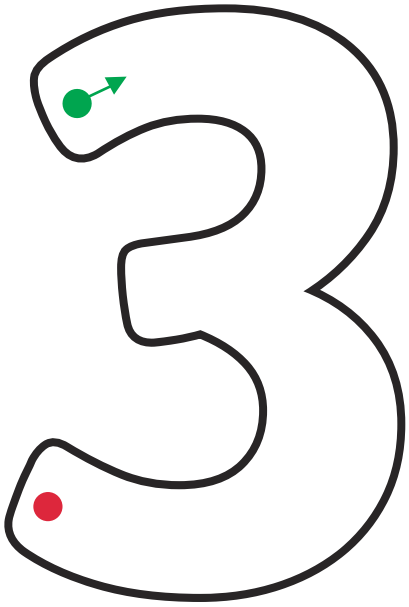

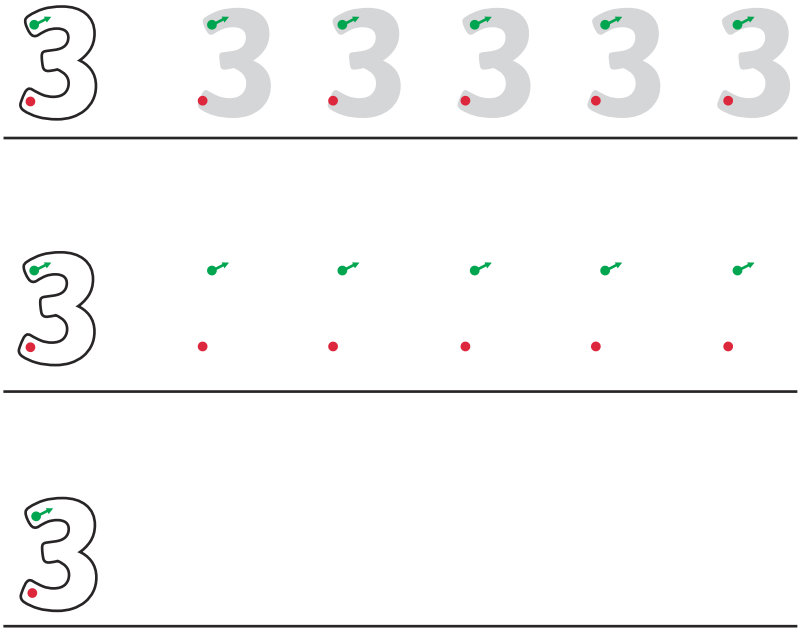

How many fingers are being shown?

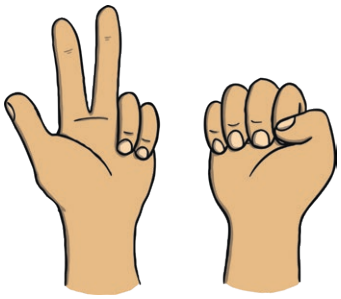

How many counters are in the ten-frame?

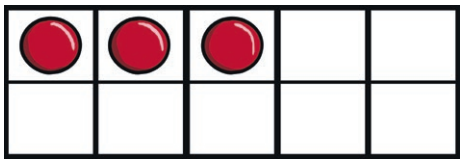

How many boats can you see?

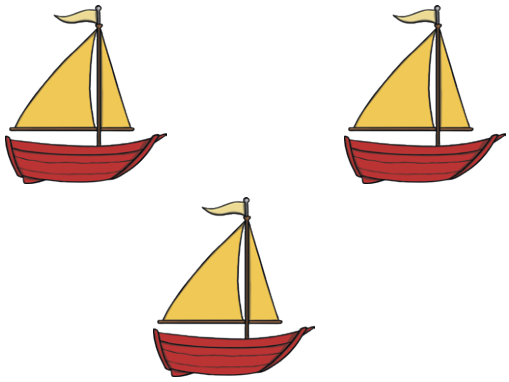

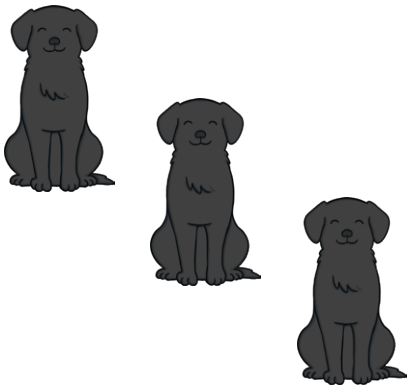

How many dogs are there?

twinkl

visit twinkl.com

twinkl Quality Standard Approved

All About Number 4
Number Formation Activity

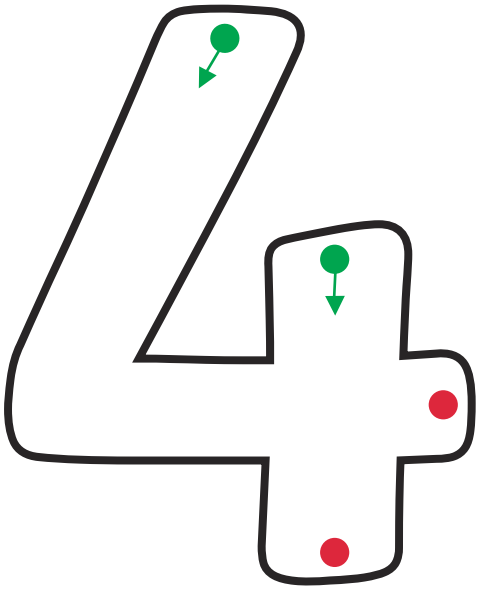

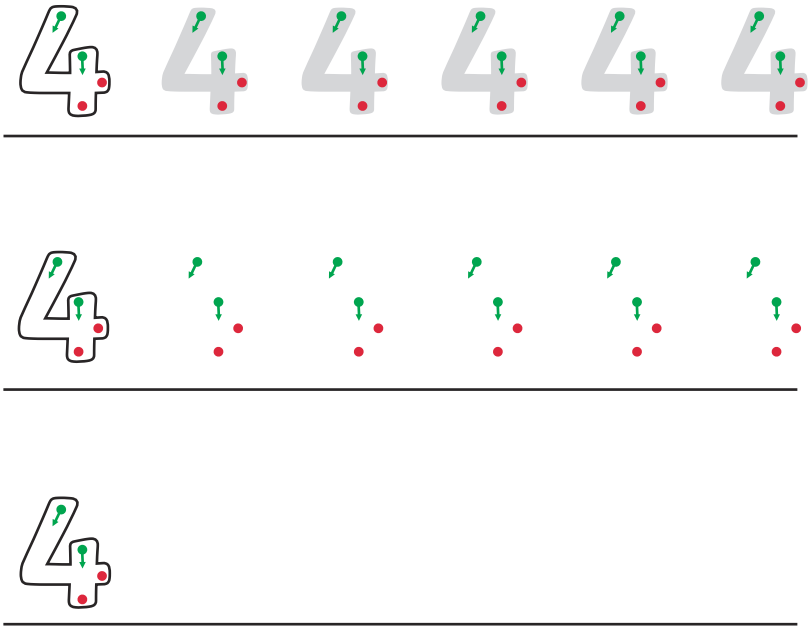

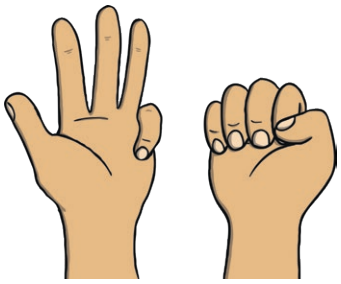

How many fingers are being shown?

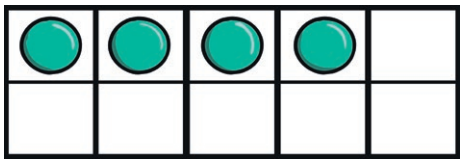

How many counters are in the ten-frame?

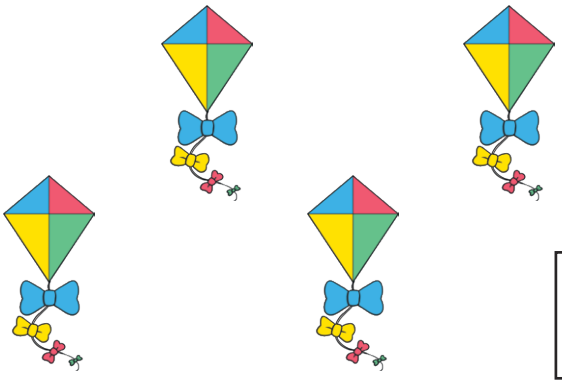

How many kites are there?

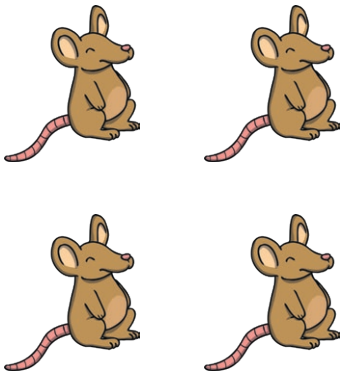

How many mice can you see?

All About Number 5
Number Formation Activity

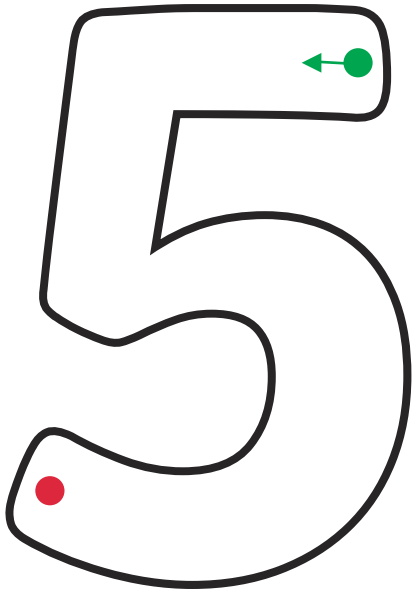

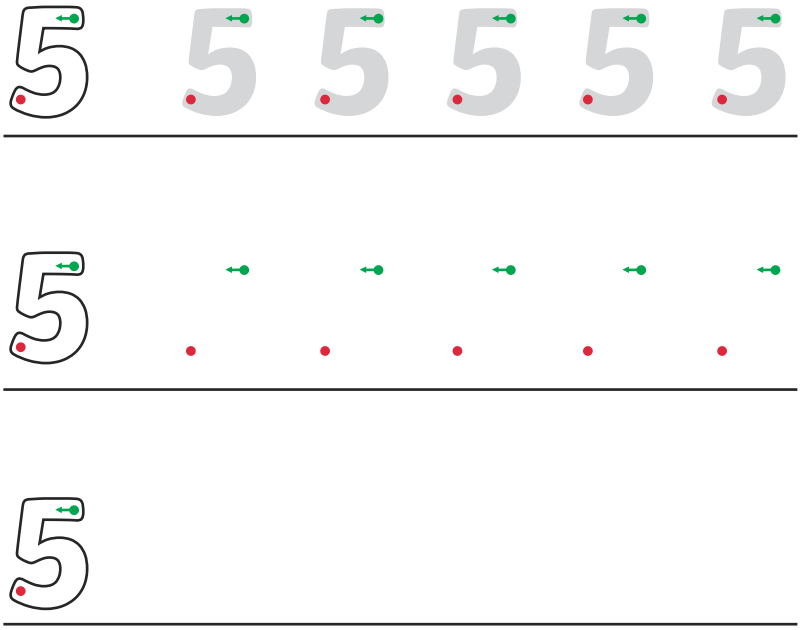

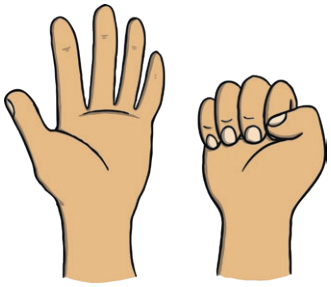

How many fingers are being shown?

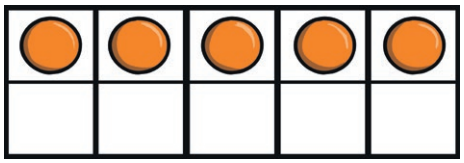

How many counters are in the ten-frame?

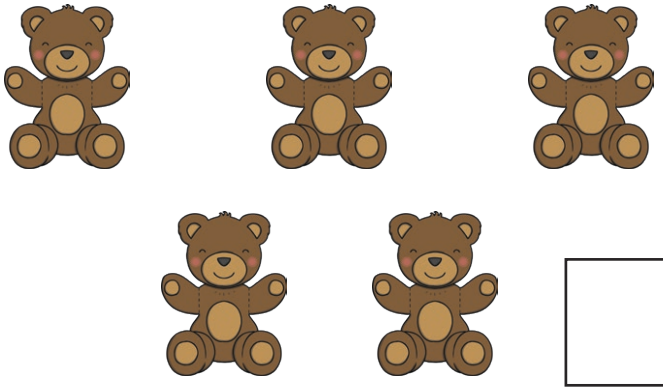

How many teddy bears are there?

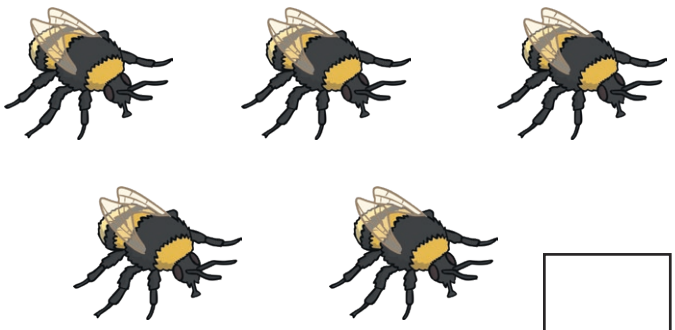

How many bees can you see?

All About Number 6
Number Formation Activity

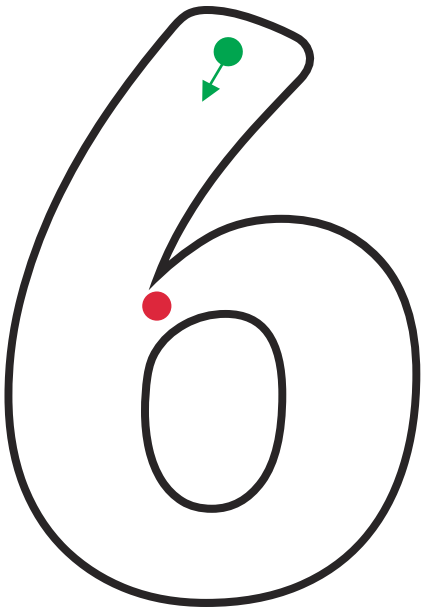

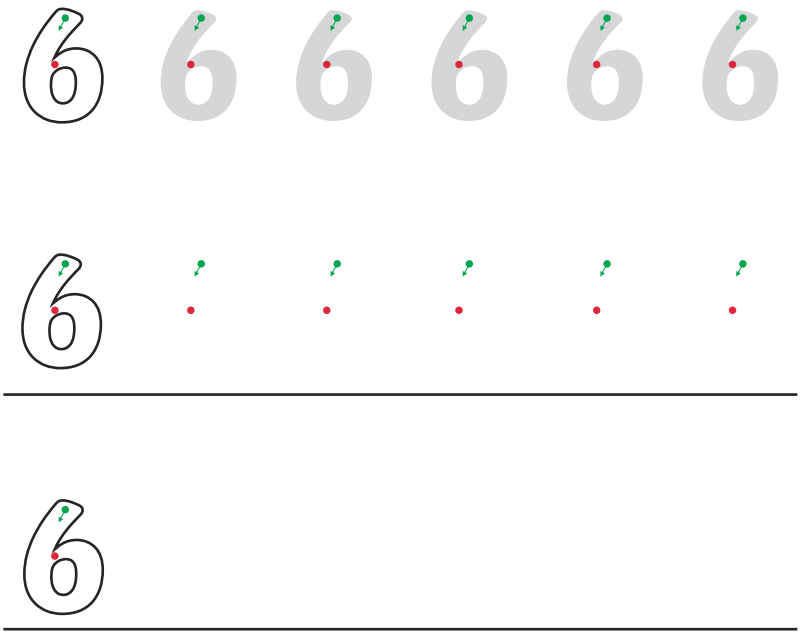

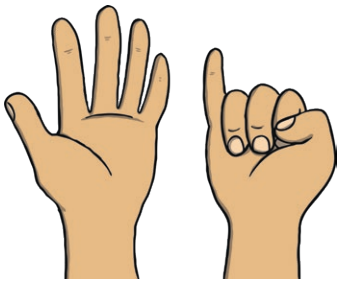

How many fingers are being shown?

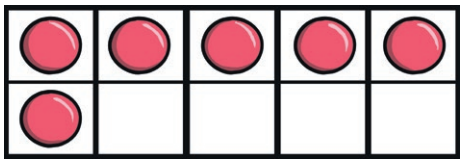

How many counters are in the ten-frame?

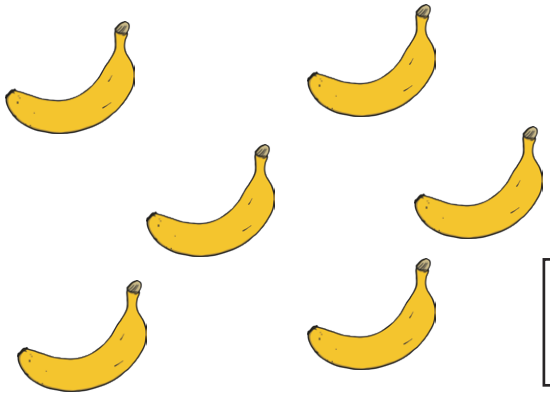

How many bananas are there?

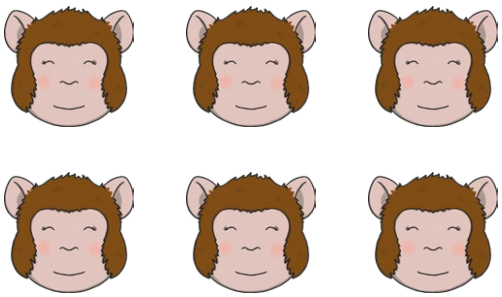

How many monkeys can you see?

All About Number 7
Number Formation Activity

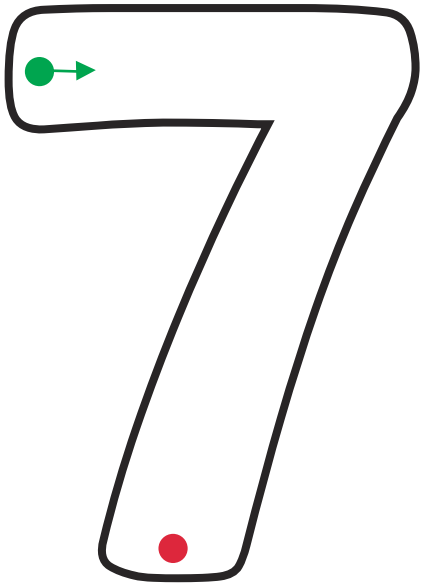

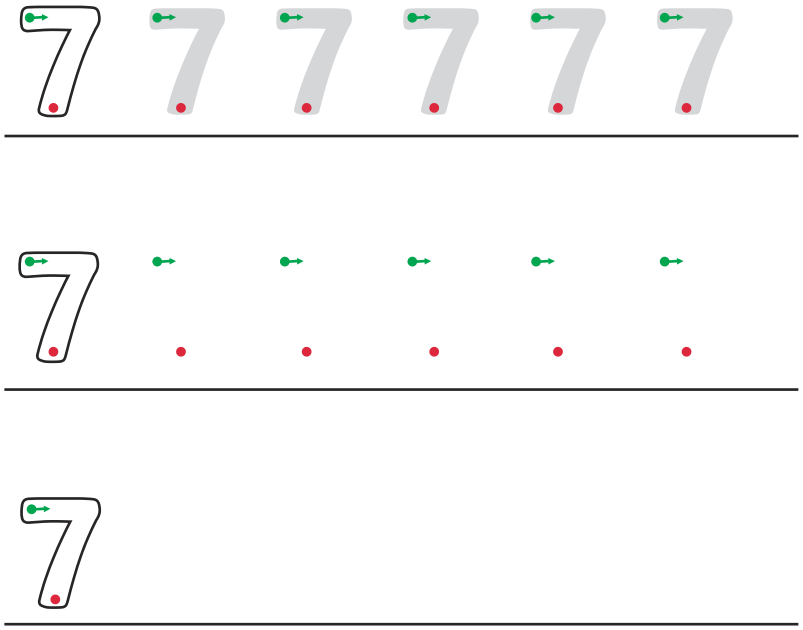

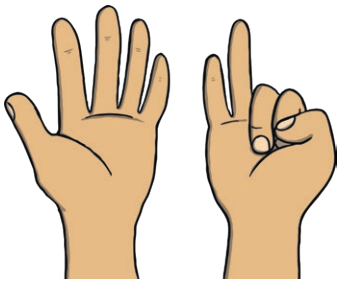

How many fingers are being shown?

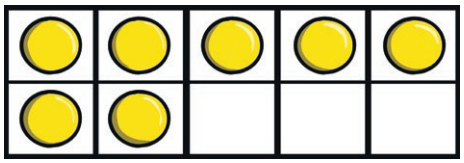

How many counters are in the ten-frame?

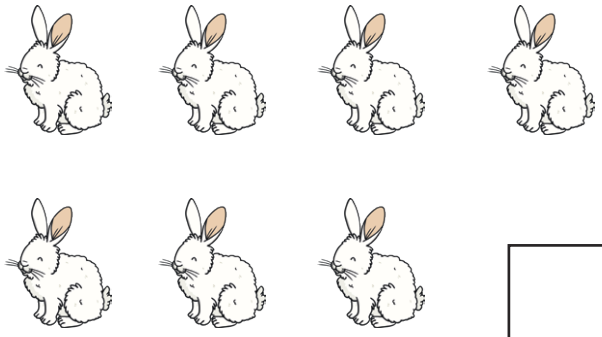

How many rabbits can you see?

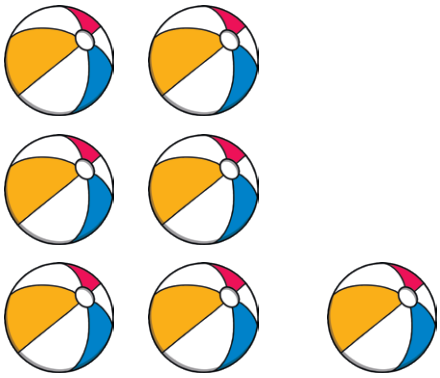

How many balls are there?

All About Number 8
Number Formation Activity

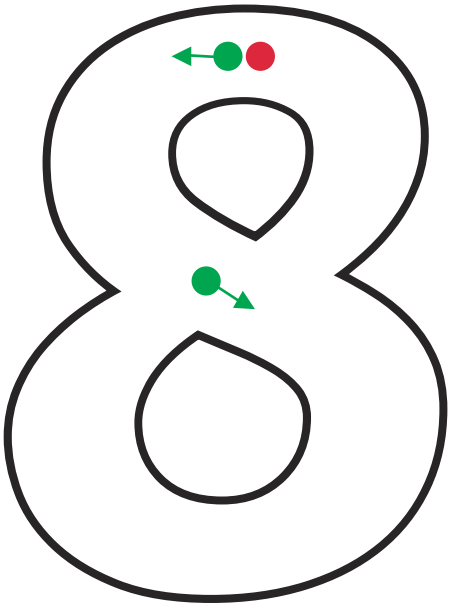

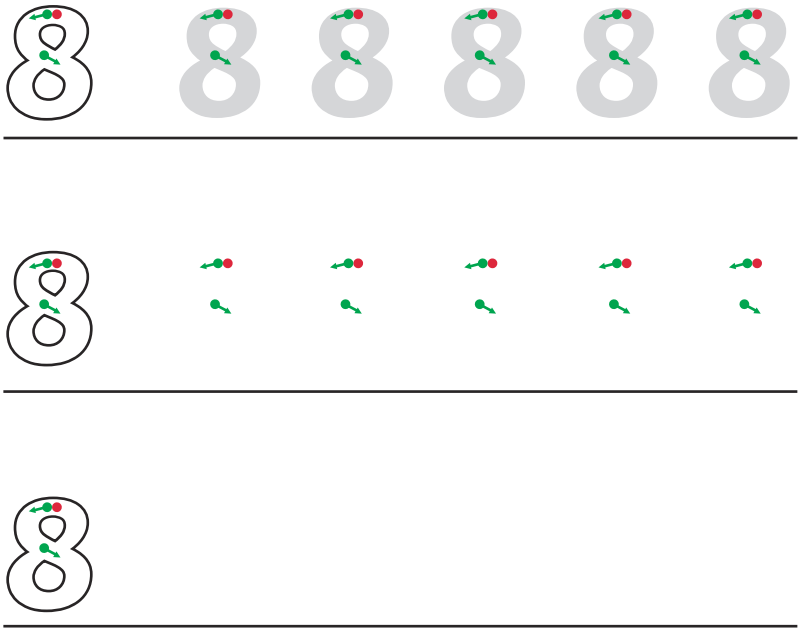

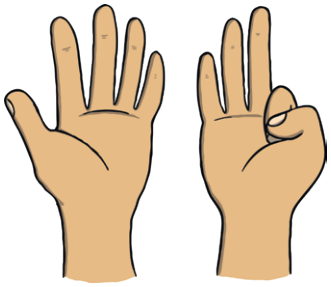

How many fingers are being shown?

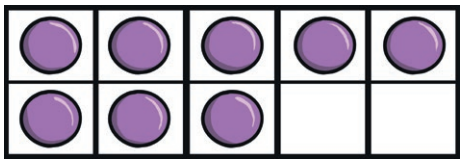

How many counters are in the ten-frame?

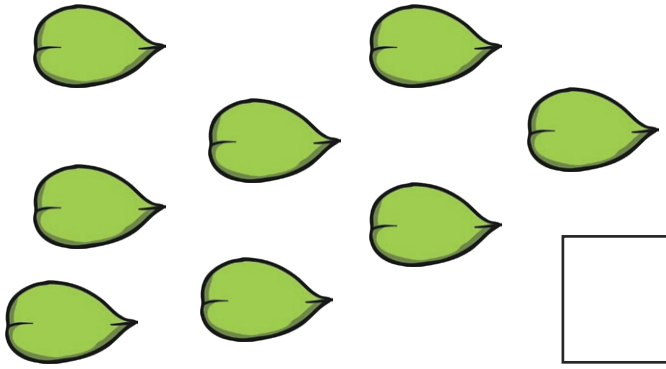

How many leaves can you see?

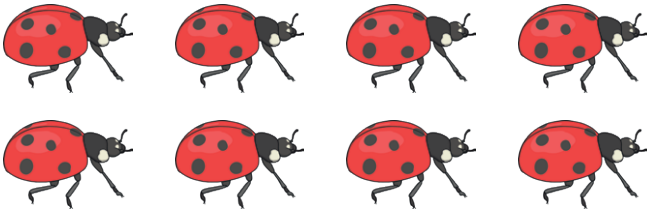

How many ladybirds are there?

All About Number 9
Number Formation Activity

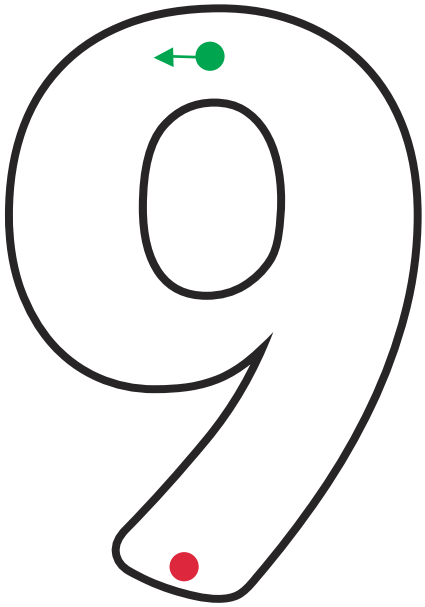

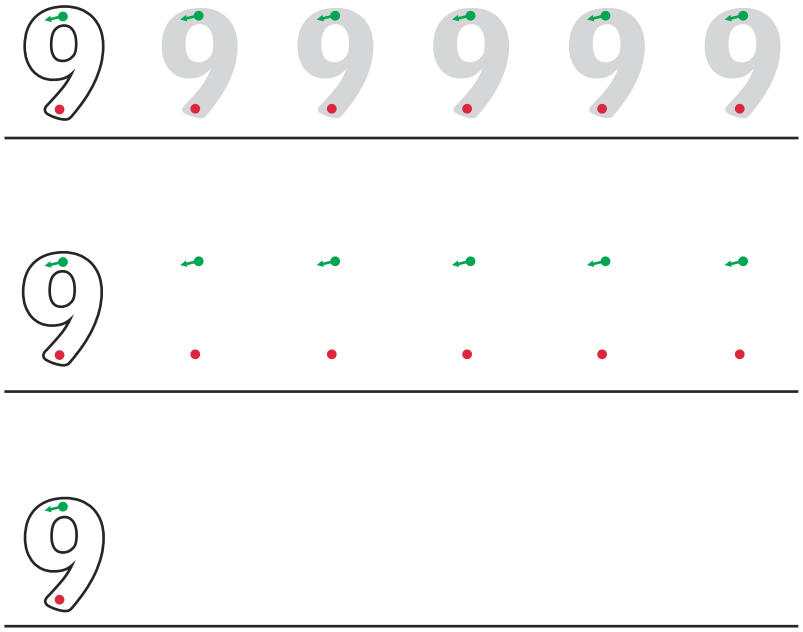

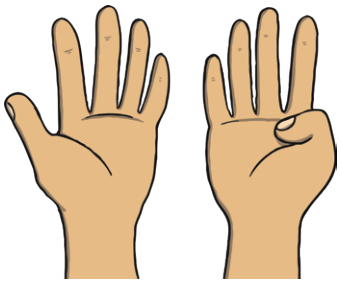

How many fingers are being shown?

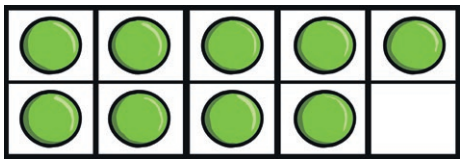

How many counters are in the ten-frame?

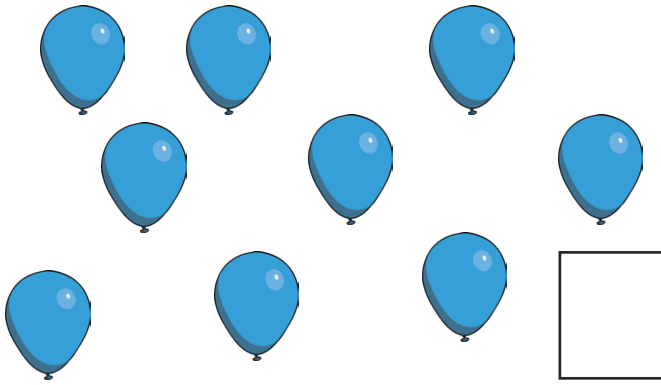

How many balloons can you see?

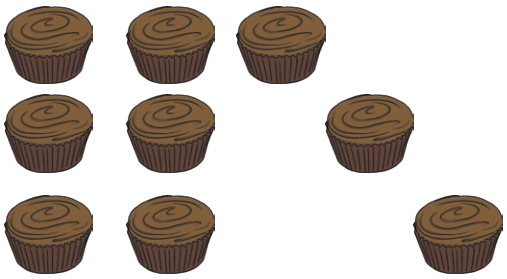

How many cakes are there?

twinkl

visit twinkl.com

twinkl Quality Standard Approved

All About Number 10
Number Formation Activity

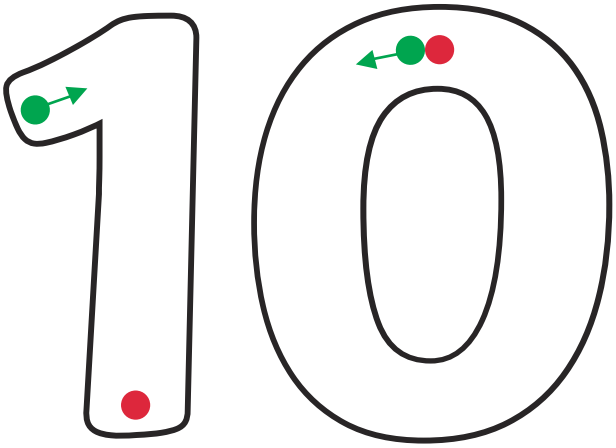

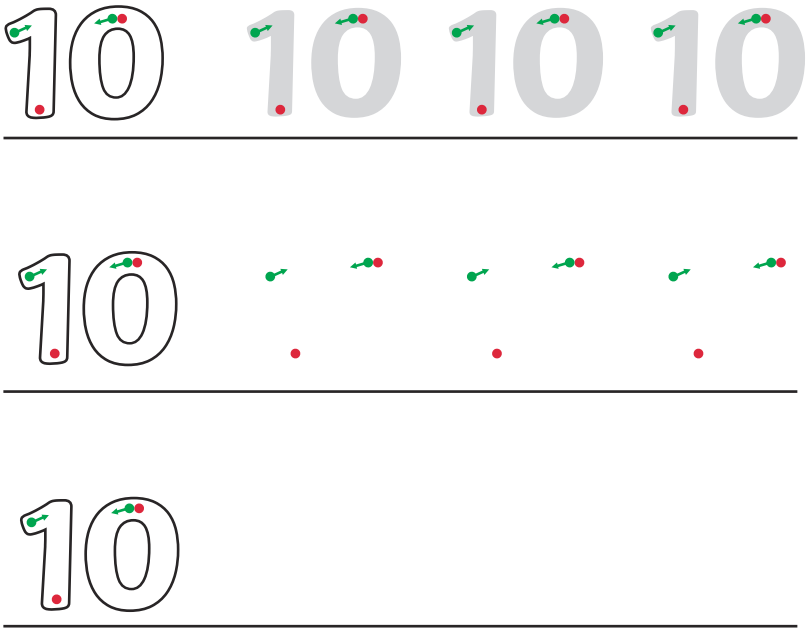

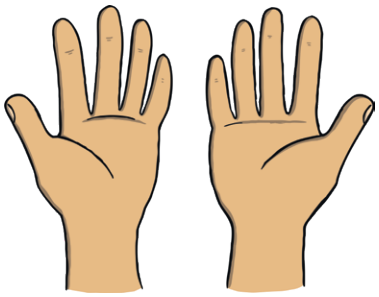

How many fingers are being shown?

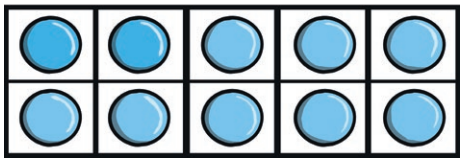

How many counters are in the ten-frame?

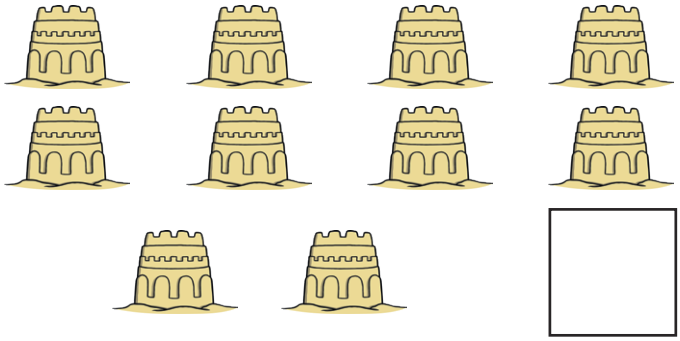

How many sandcastles can you see?

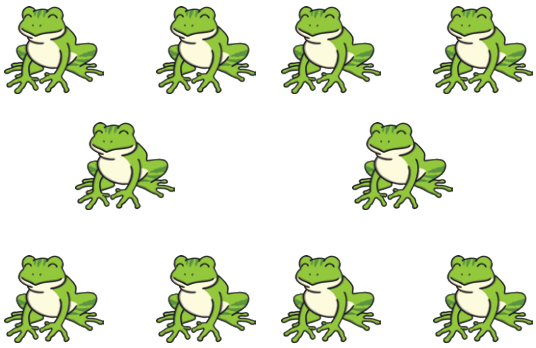

How many frogs are there?